MINISTRY OF EDUCATION
PRIMARY ENGAGEMENT PROGRAMME
GRADE ONE - TERM 2
SUBJECT: MATHEMATICS
WEEK 1 - REVIEW
TOPIC: EQUAL SETS

NAME: _____ DATE: _____

1. Complete the table below:

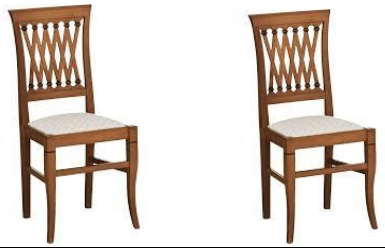	=	
	=	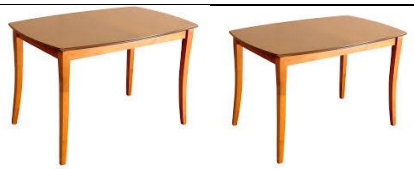
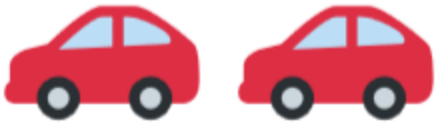	=	
	=	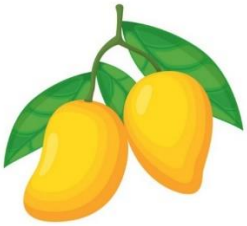

2. Place a tick (✓) in the box if the sets are equal.

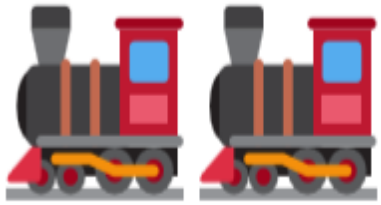	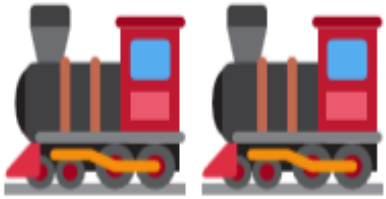	
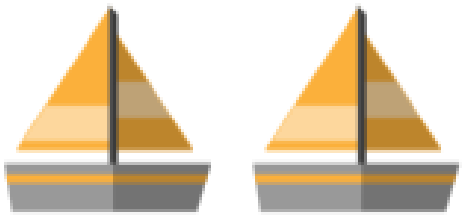	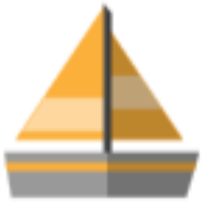	
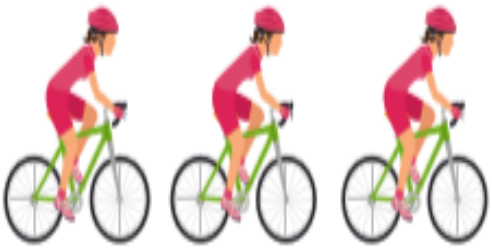	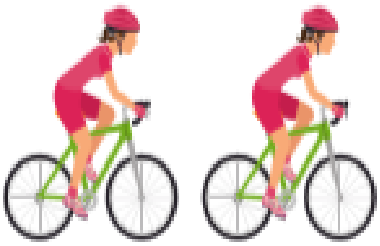	
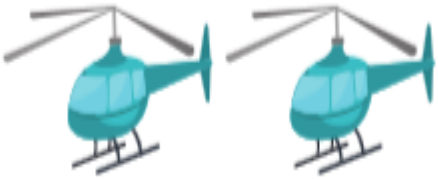	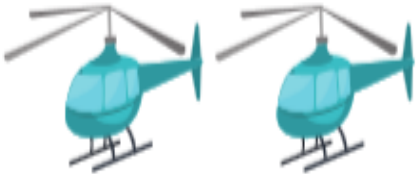	